Determining an Appropriate Viewing Window for Graphing Lines

Graph each line by finding an appropriate viewing window which includes the x- and y-intercepts.

1. $2x + 4y = 96$

2. $3x - y = 42$

3. $x + 3y = 75$

4. $2x - 8y = 120$

Determining an Appropriate Viewing Window for Graphing Lines

ANSWERS MAY VARY

Graph each line by finding an appropriate viewing window which includes the x- and y-intercepts.

1.

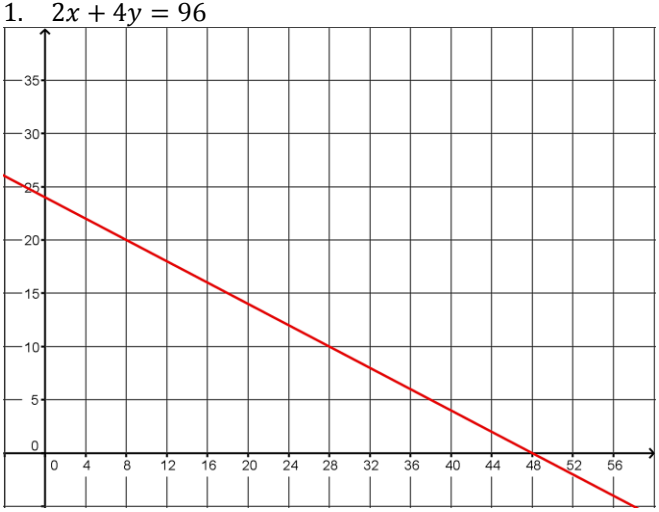

$2x + 4y = 96$

2.

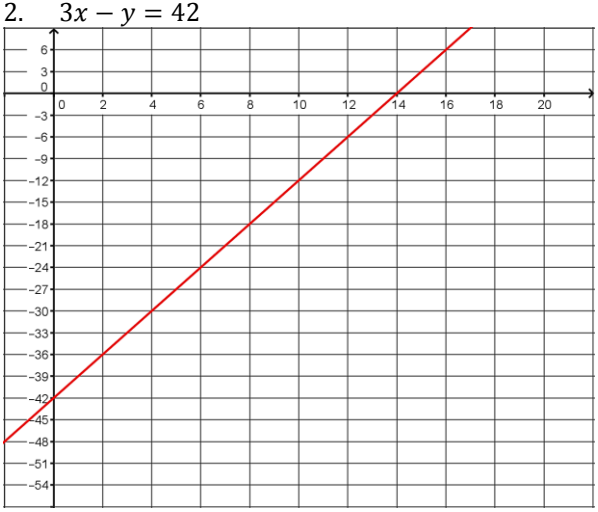

$3x - y = 42$

3.

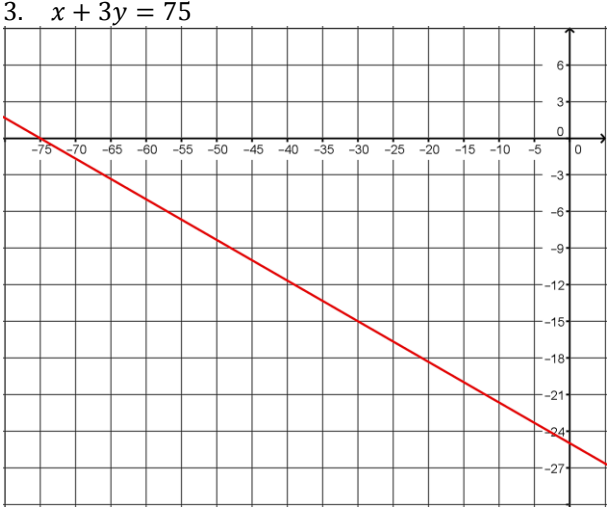

$x + 3y = 75$

4.

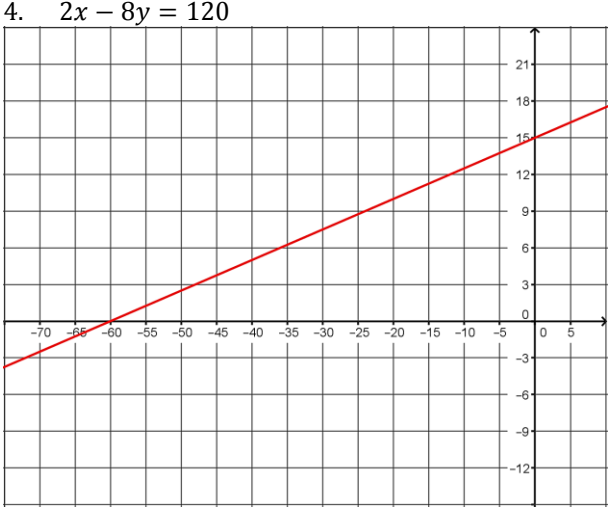

$2x - 8y = 120$