Name _____ Class _____ Date _____

Practice 4-6

Congruence in Right Triangles

Write a two-column proof.

1.

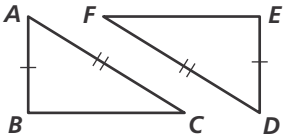

Given: $\overline{AB} \perp \overline{BC}$, $\overline{ED} \perp \overline{FE}$, $\overline{AB} \cong \overline{ED}$, $\overline{AC} \cong \overline{FD}$
Prove: $\triangle ABC \cong \triangle DEF$

2.

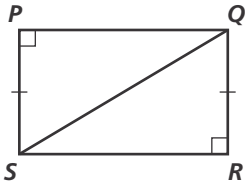

Given: $\angle P$ and $\angle R$ are right angles, $\overline{PS} \cong \overline{QR}$
Prove: $\triangle PQS \cong \triangle RSQ$

Write a flow proof.

3.

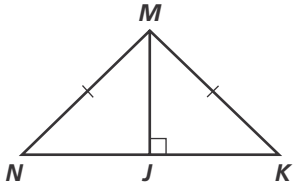

Given: $\overline{MJ} \perp \overline{NK}$, $\overline{MN} \cong \overline{MK}$
Prove: $\triangle MJN \cong \triangle MJK$

4.

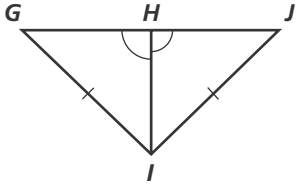

Given: $\overline{GI} \cong \overline{JI}$, $\angle GHI \cong \angle JHI$
Prove: $\triangle IHG \cong \triangle IHJ$

What additional information do you need to prove each pair of triangles congruent by the HL Theorem?

5.

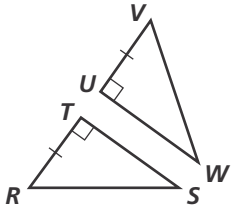

6.

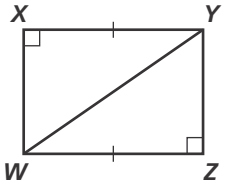

7.

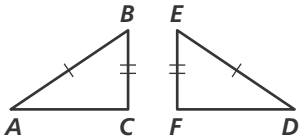

8.

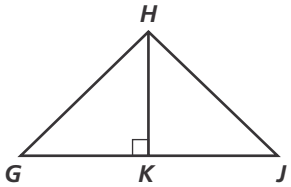

9.

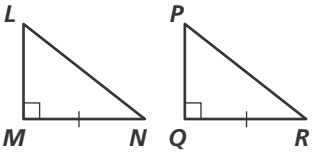

10.

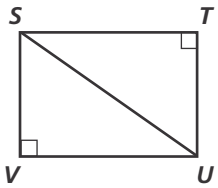

11.

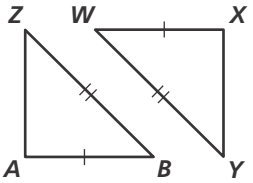

12.

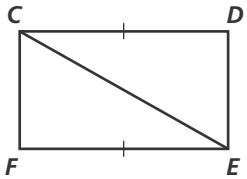

13.

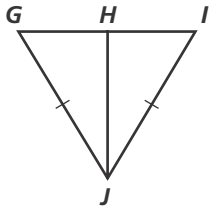

© Pearson Education, Inc. All rights reserved.