Name _____ Class _____ Date _____

Reteaching 4-2

Triangles Congruent by SSS and SAS

OBJECTIVE: Proving two triangles congruent using the SSS and SAS postulates

MATERIALS: Ruler, protractor

Example

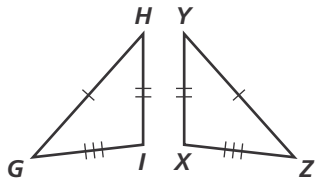

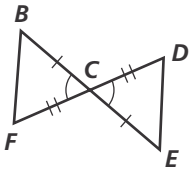

Name the triangle congruence postulate you can use to prove each pair of triangles congruent.

a. Because three sides of $\triangle GHI$ are congruent to three sides of $\triangle ZXY$, $\triangle GHI \cong \triangle ZYX$ by the SSS Postulate.

b. Because two sides and the included angle of $\triangle BCF$ are congruent to two sides and the included angle of $\triangle ECD$, $\triangle BCF \cong \triangle ECD$ by the SAS Postulate.

Exercises

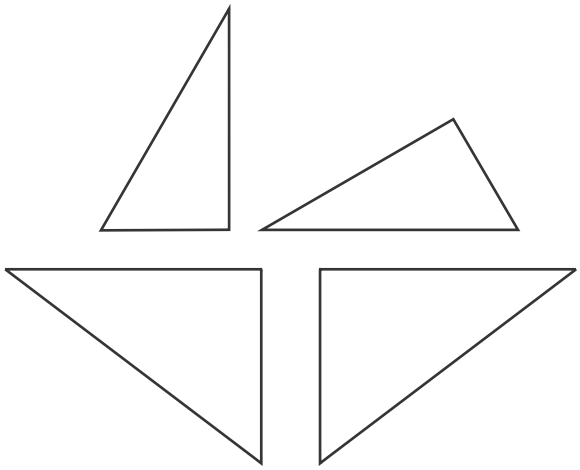

Refer to the triangles at the right.

1. Use a ruler to show that the top two triangles at the right are congruent by the SSS Postulate.
2. Use a ruler and a protractor to show that the two large triangles at the right are congruent by the SAS Postulate.

Name the triangle congruence postulate you can use to prove each pair of triangles congruent. Then state the triangle congruence.

3.

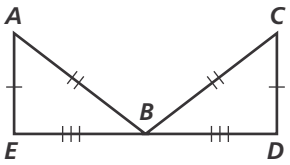

4.

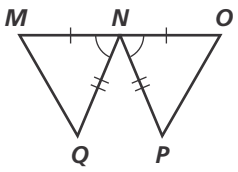

5.

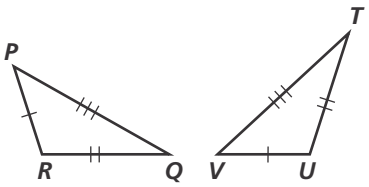

6.

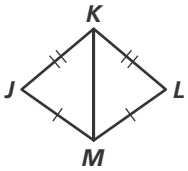

7.

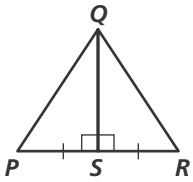

8.

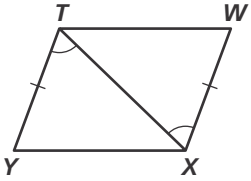

© Pearson Education, Inc. All rights reserved.